Entry Screener ‘A’

1.

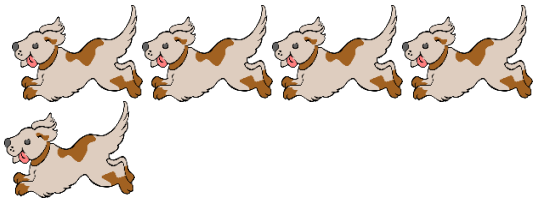

How many dogs?

2. A cage holds 2 hamsters. 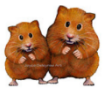

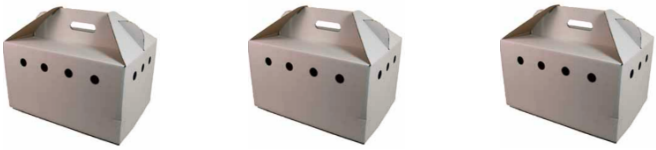

Count the hamsters in these cages:

3.

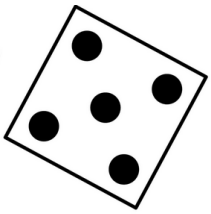

What number is shown here?

4.

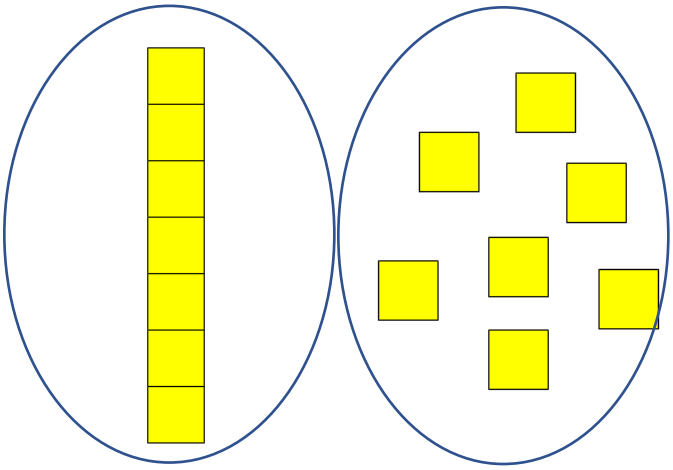

Are these two sets the same number?

5. Draw 11 circles.

6.

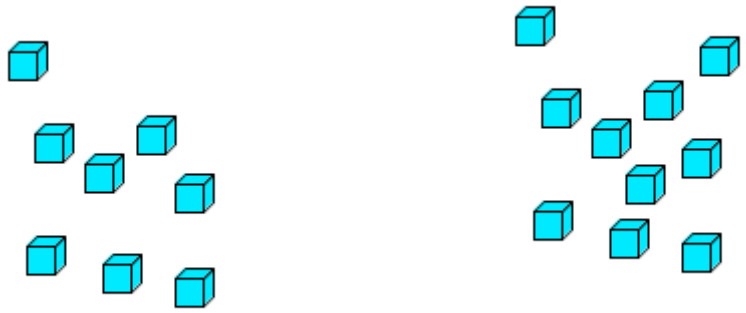

Circle the set that has more blocks.

7.

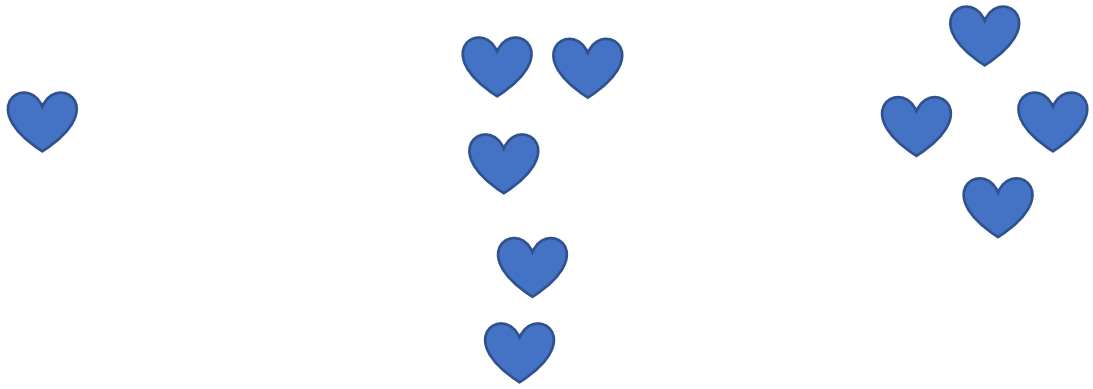

Circle the set that has fewer than 4.

8.

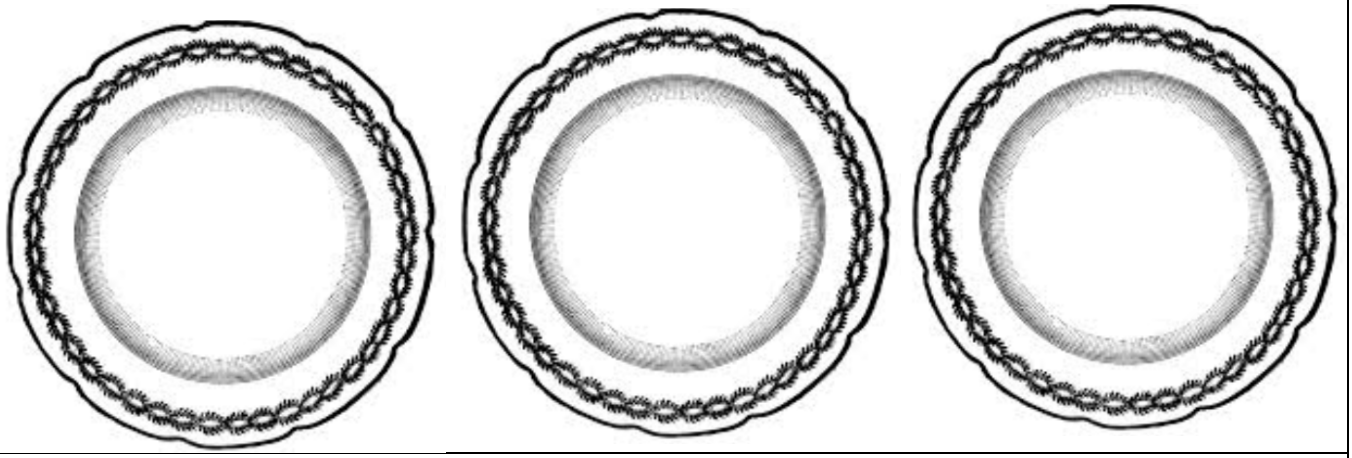

There are 6 cookies. Share them equally on the three plates by drawing cookies on the plates:

9.

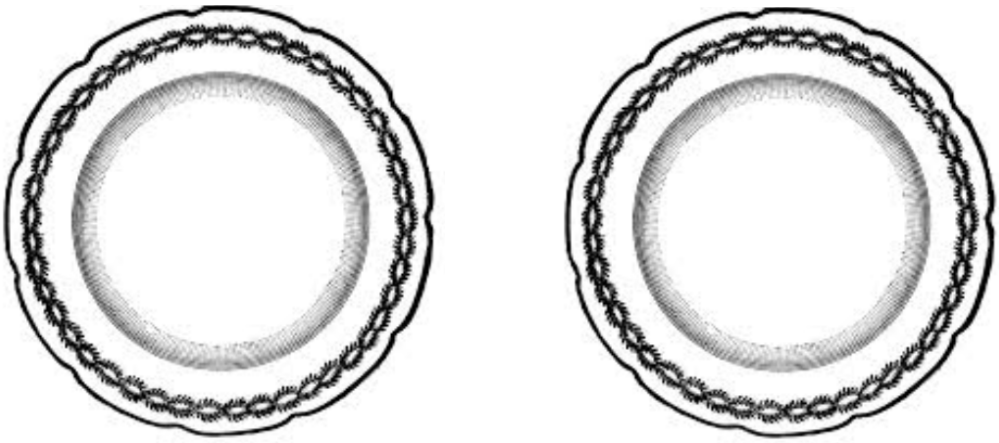

There are 6 cookies. Share them equally on the two plates by drawing cookies on the plates:

10. Circle the number that is two more than 10.

8 9 11 12 14

11.

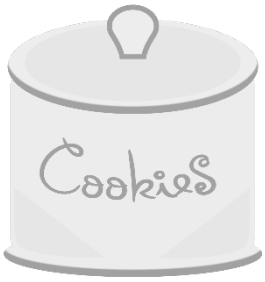

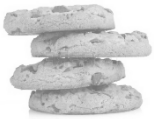

The cookie jar has 8 cookies in it. There are 4 more cookies beside the jar. How many cookies are there altogether?

8

12. 5 + 4 =	13. 8 + 6 =
14. 8 - 5 =	15. 15 - 7 =

16.

9 - 0 =

17.

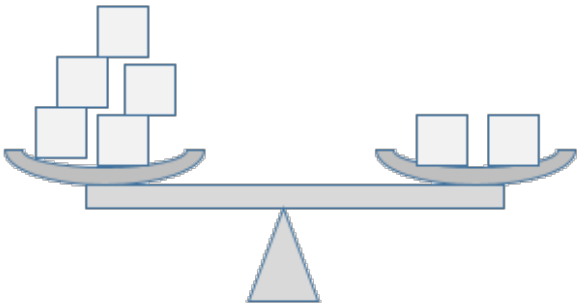

Draw blocks to make this scale balance:

18.

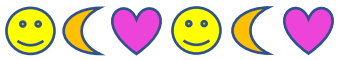

Complete the pattern.

_____ _____ _____ _____ _____ _____